Tree Ring Activity Sheet

How old is this tree?

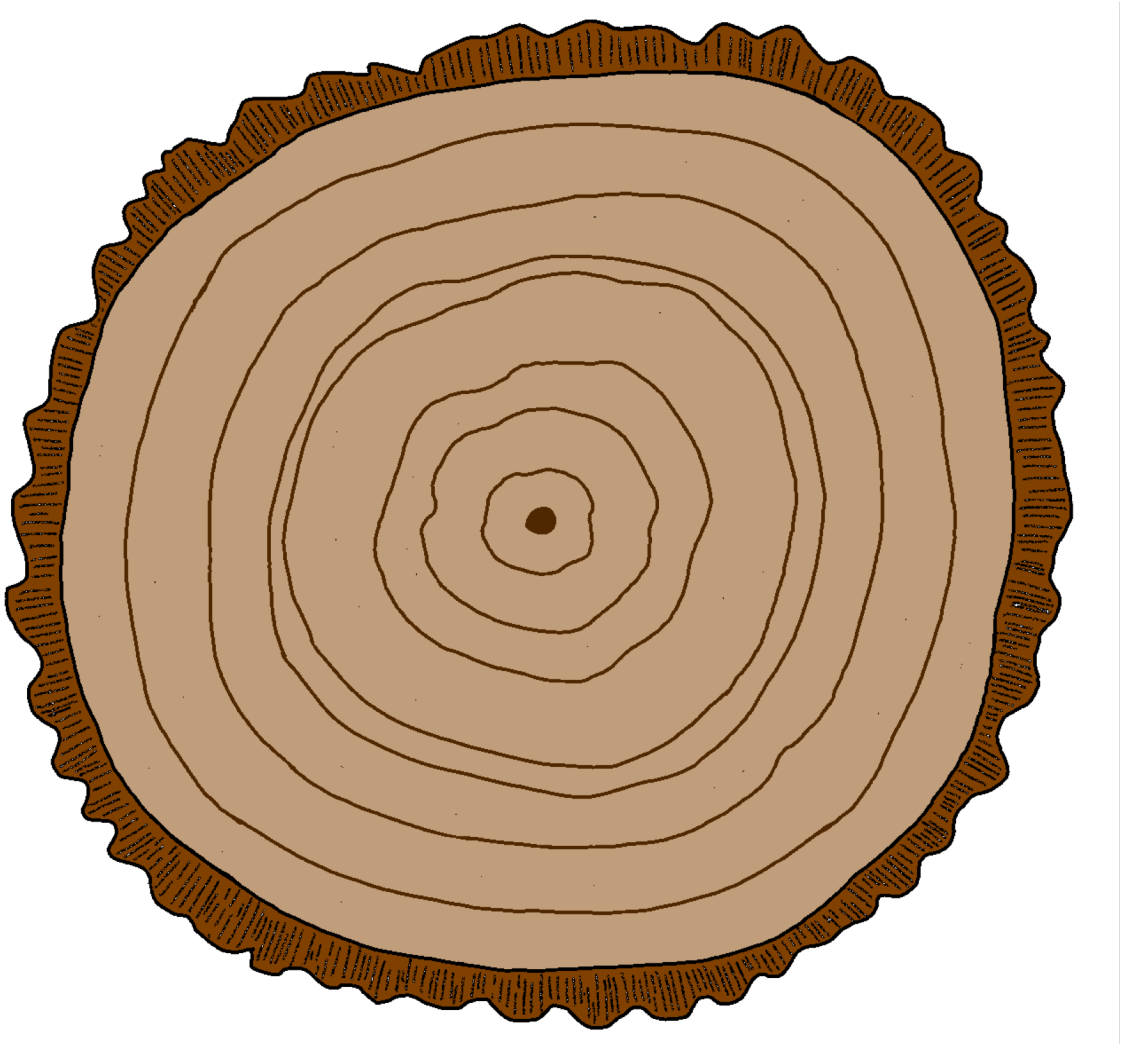

Remember, don’t count the pith (middle) or the bark

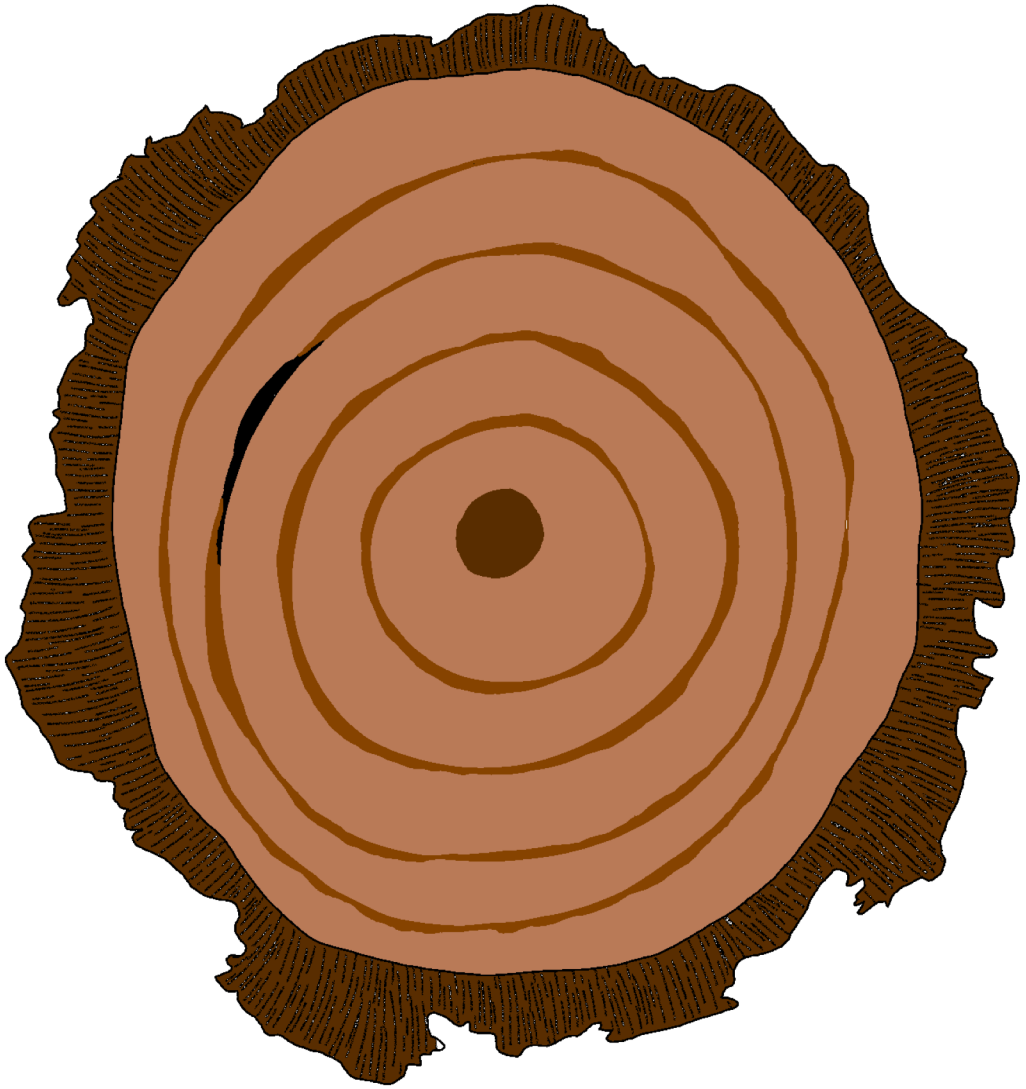

How old is this tree?

Can you find the fire scar?
How old was the tree when there was a fire?

How old is this tree?

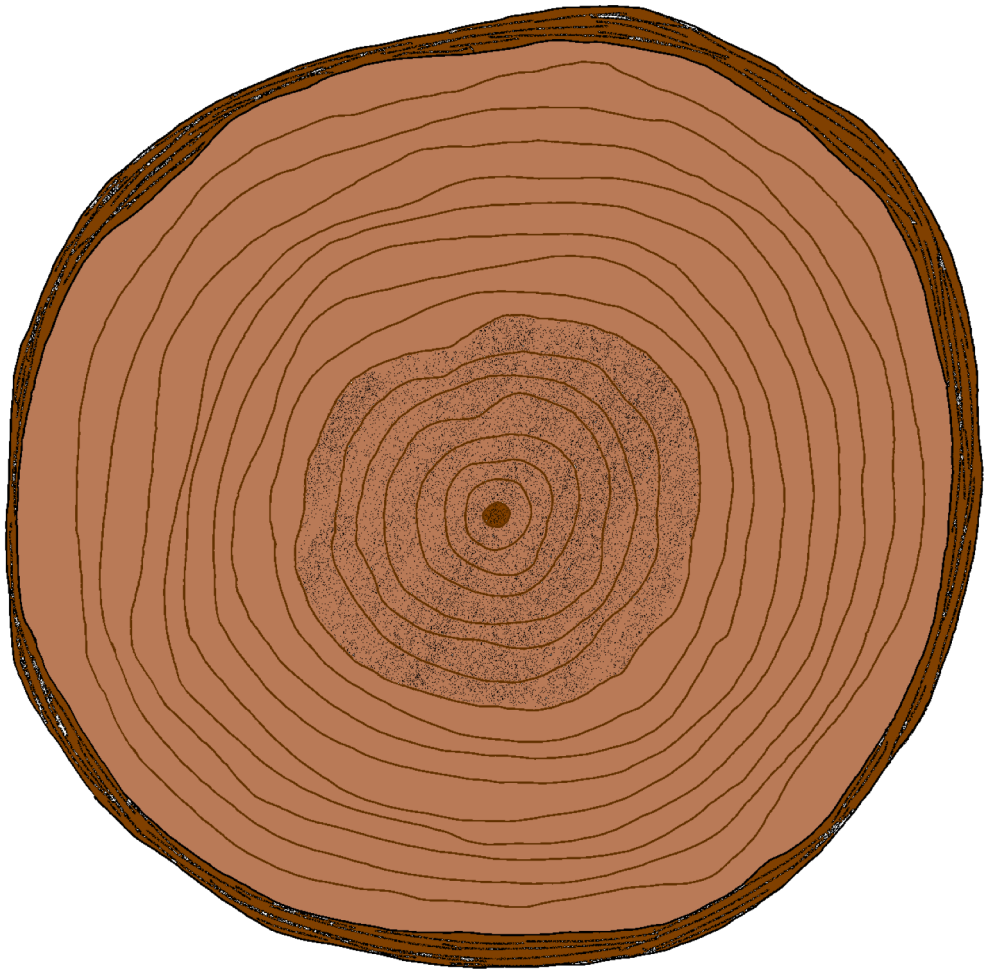

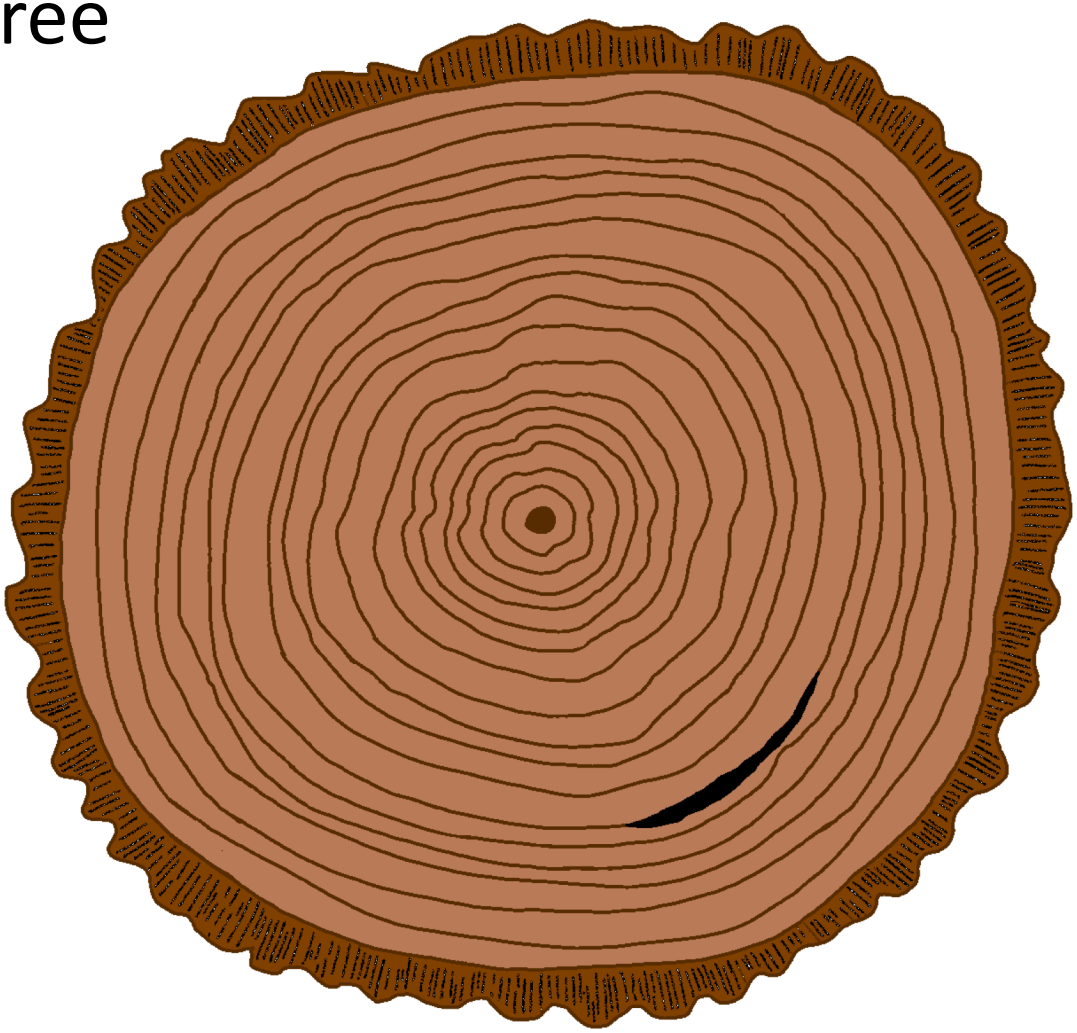

How old is this tree?

How old was this tree when there was a fire?

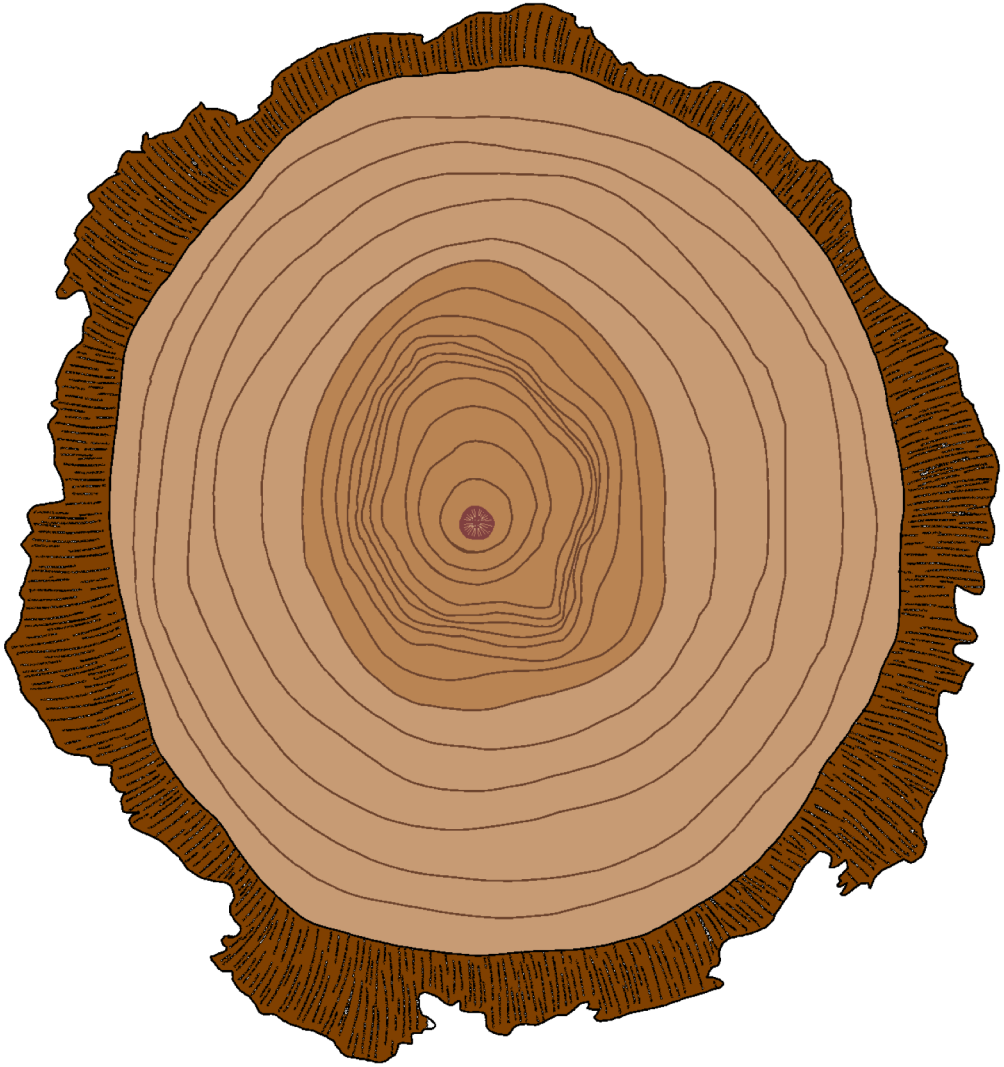

How old is this tree?

Which years had the best growing conditions (like enough water and sunlight for the tree to grow)?

Which years were there poor growing conditions?

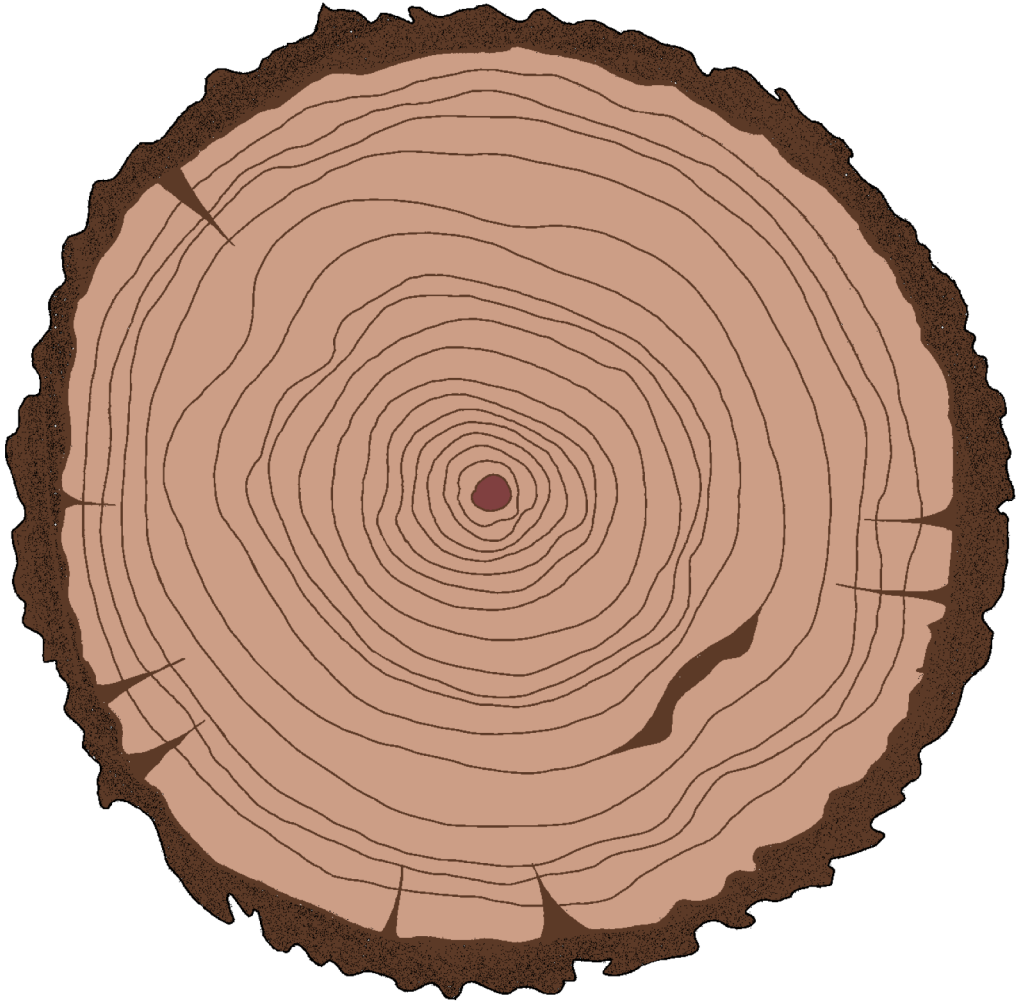

How old is this tree?

How old was this tree when there was a fire?

Which years had the best and worst growing conditions?

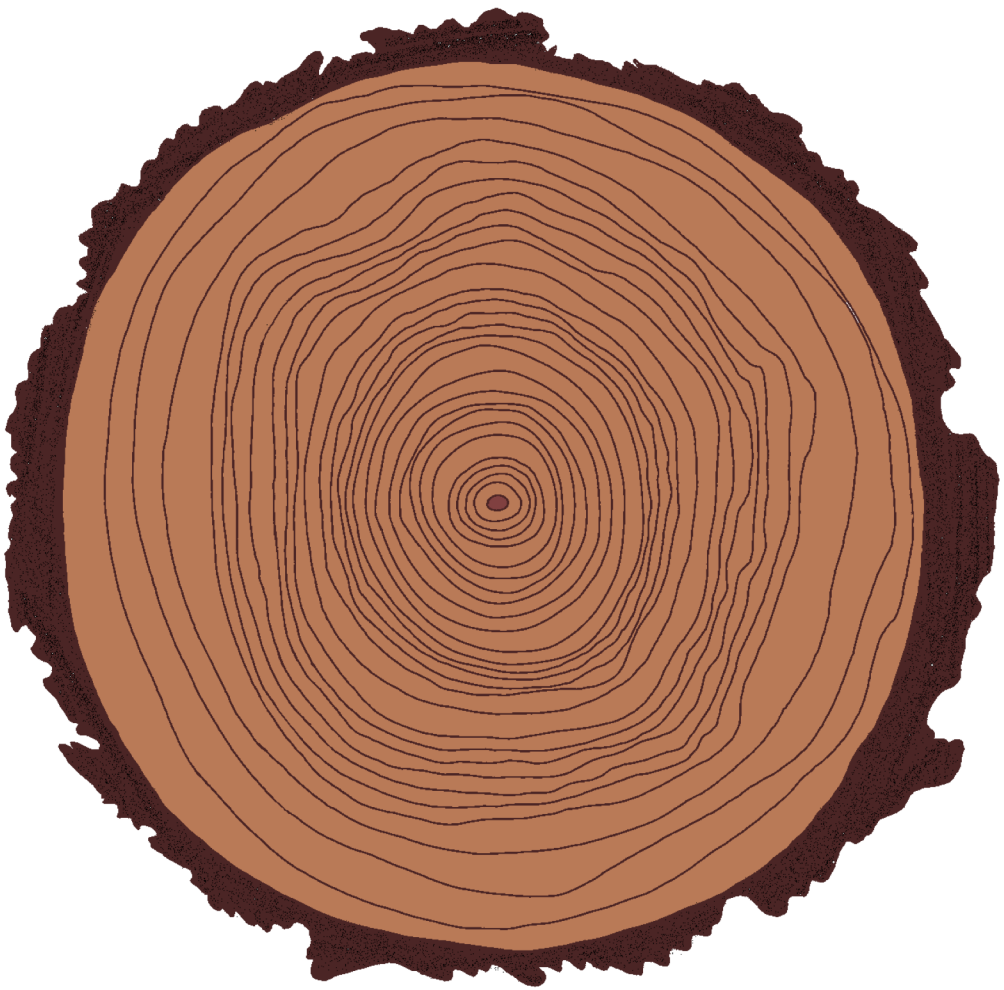

How old is this tree?

How old was this tree when there was a fire?

Which years had the best and worst growing conditions?

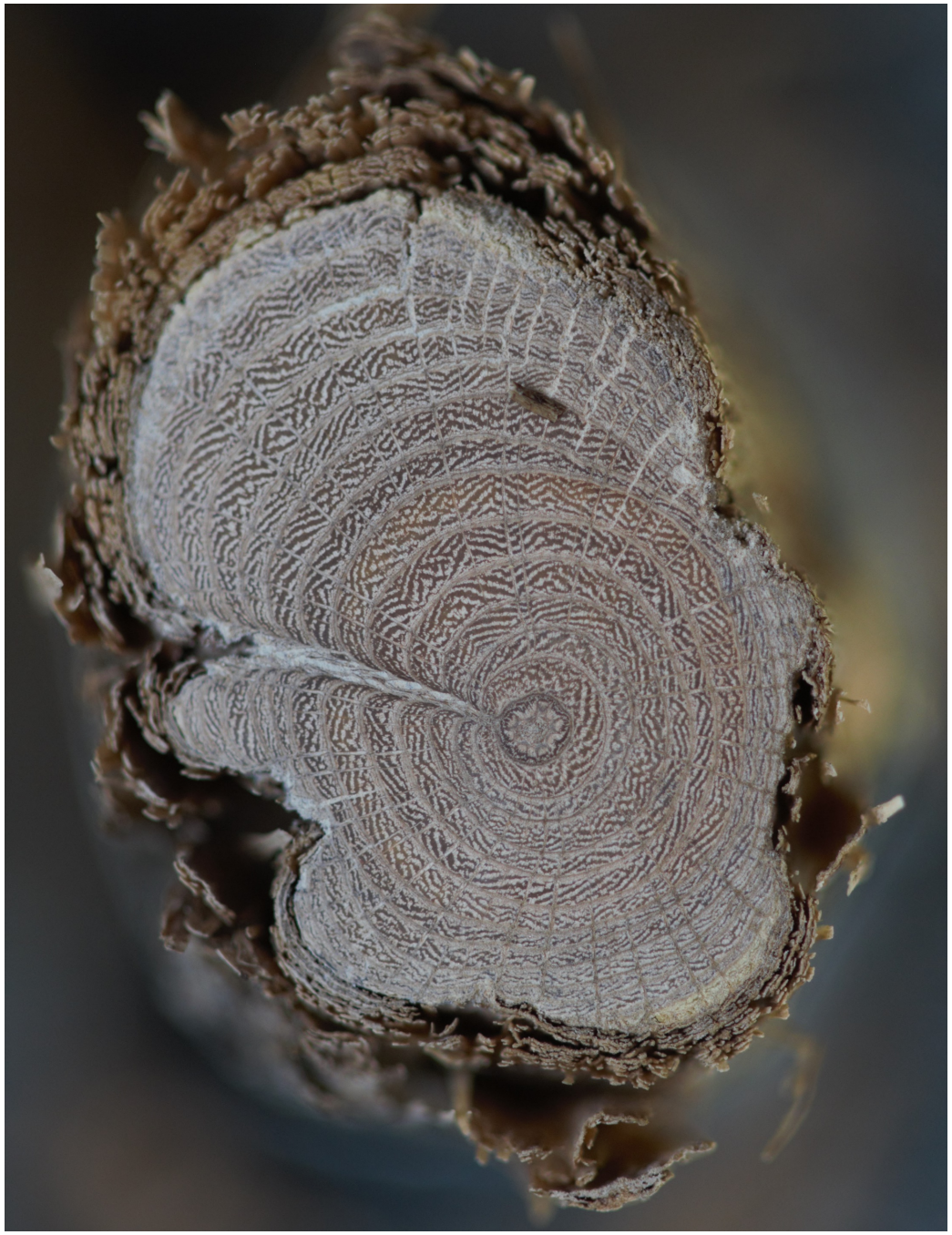

This is a sagebrush cross-section.

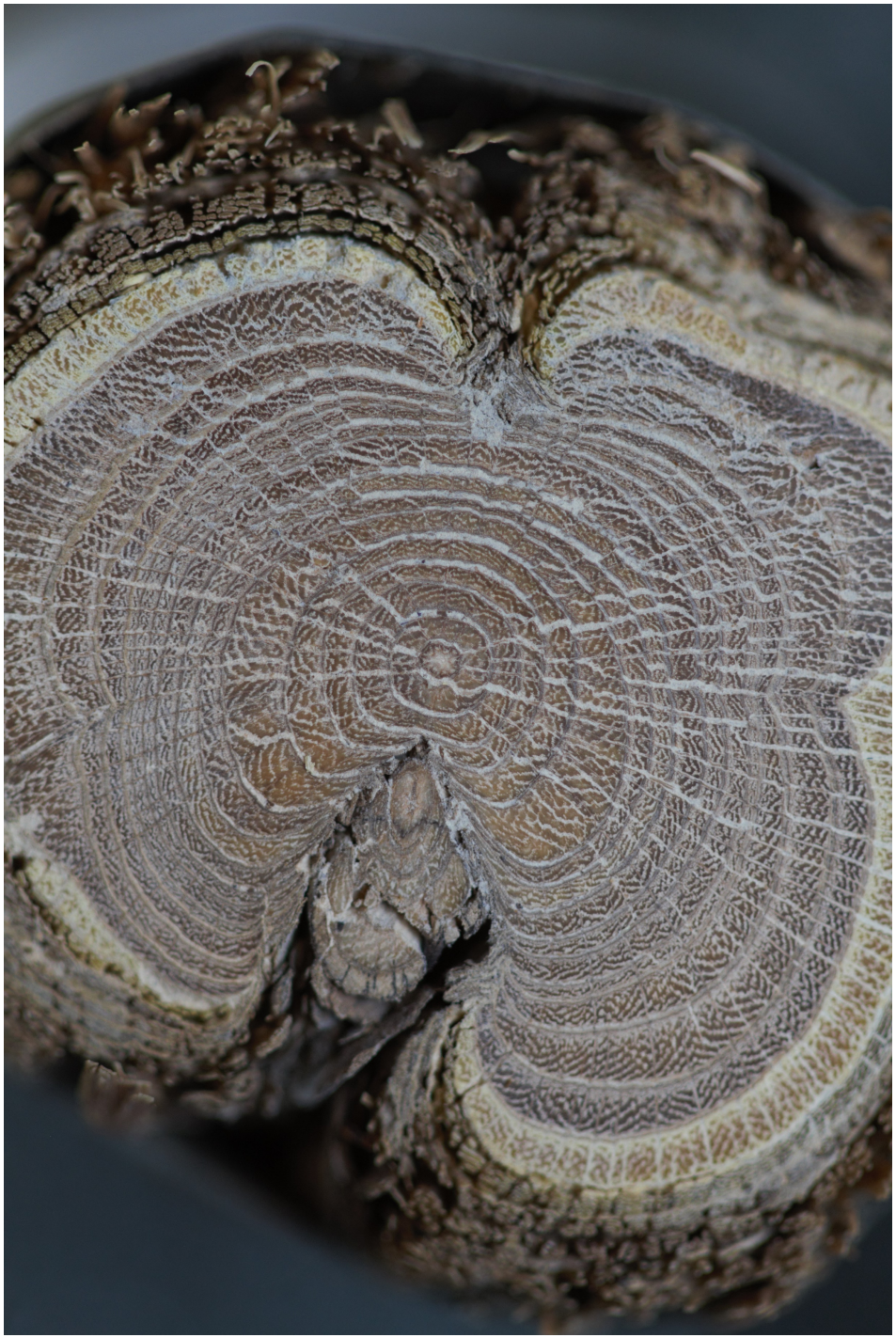

How old is this sagebrush plant?

How old is this sagebrush plant?

Answers

How old is this tree?

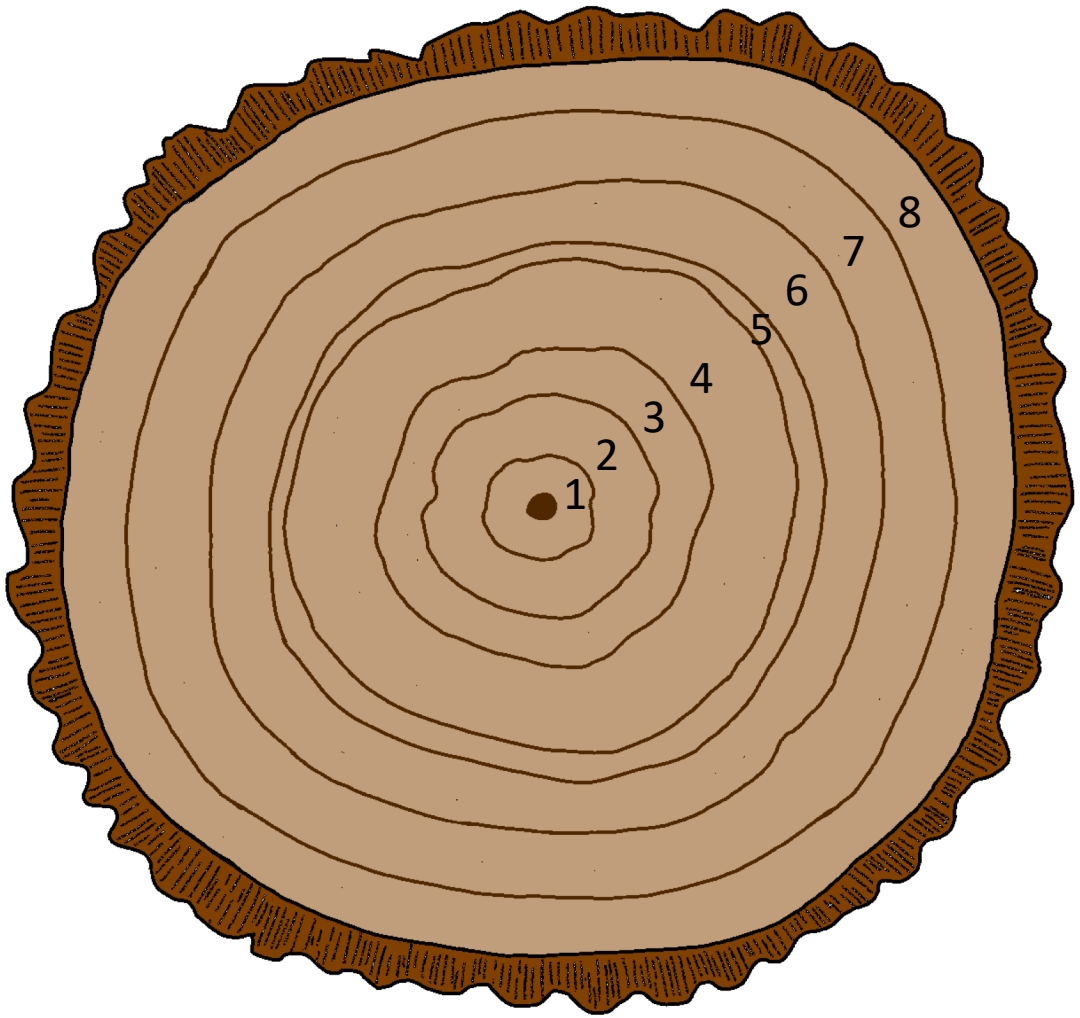

8 years old

How old is this tree?
5 years old

Can you find the fire scar?

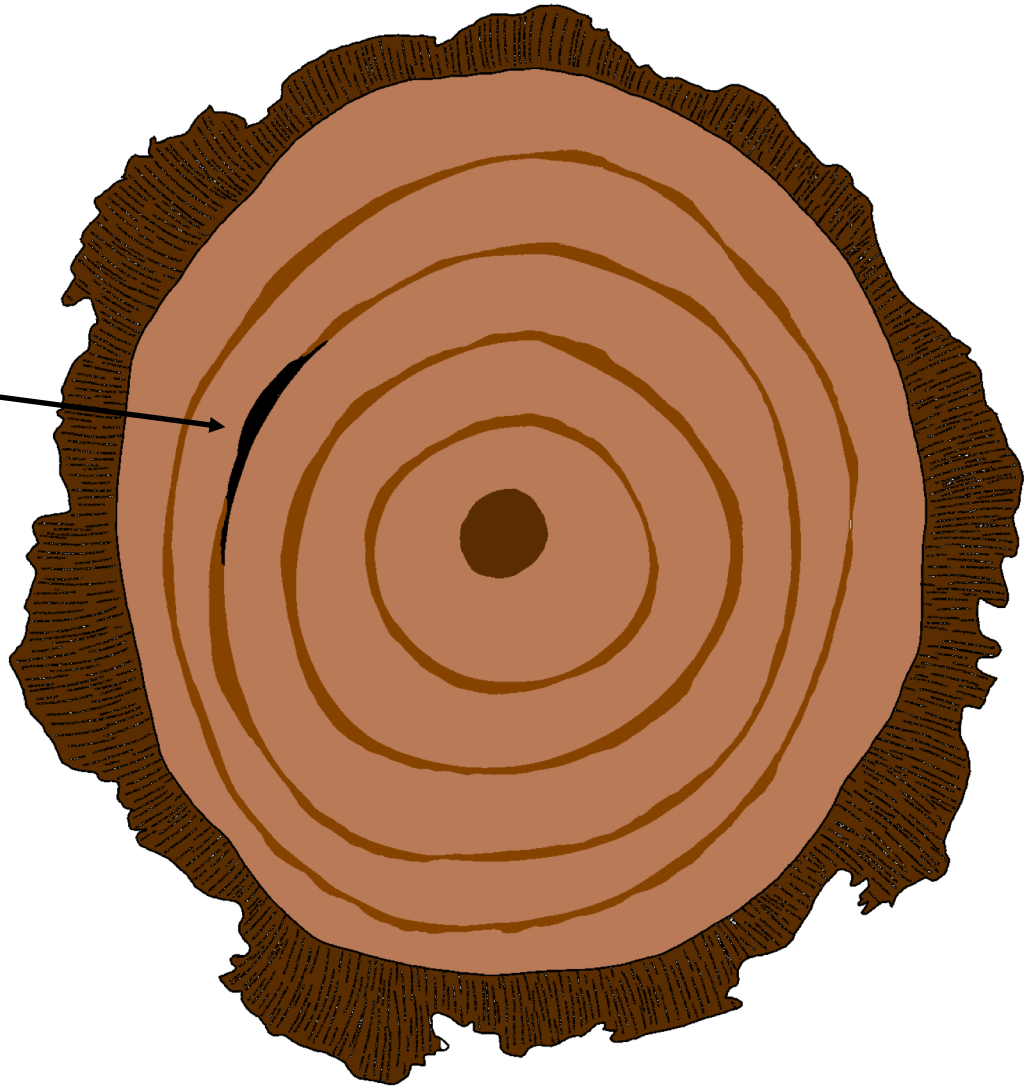

How old was the tree when there was a fire?
3 years old

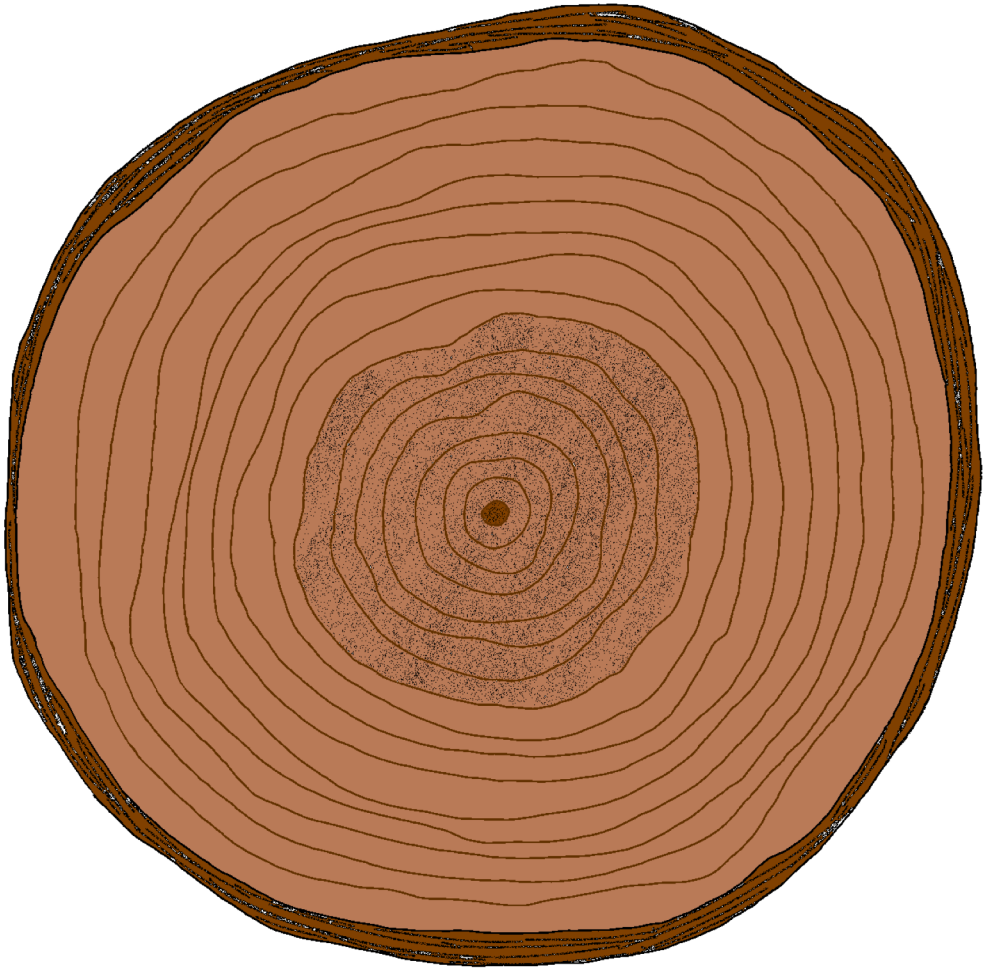

How old is this tree?
16 years old

How old is this tree?
18 years old

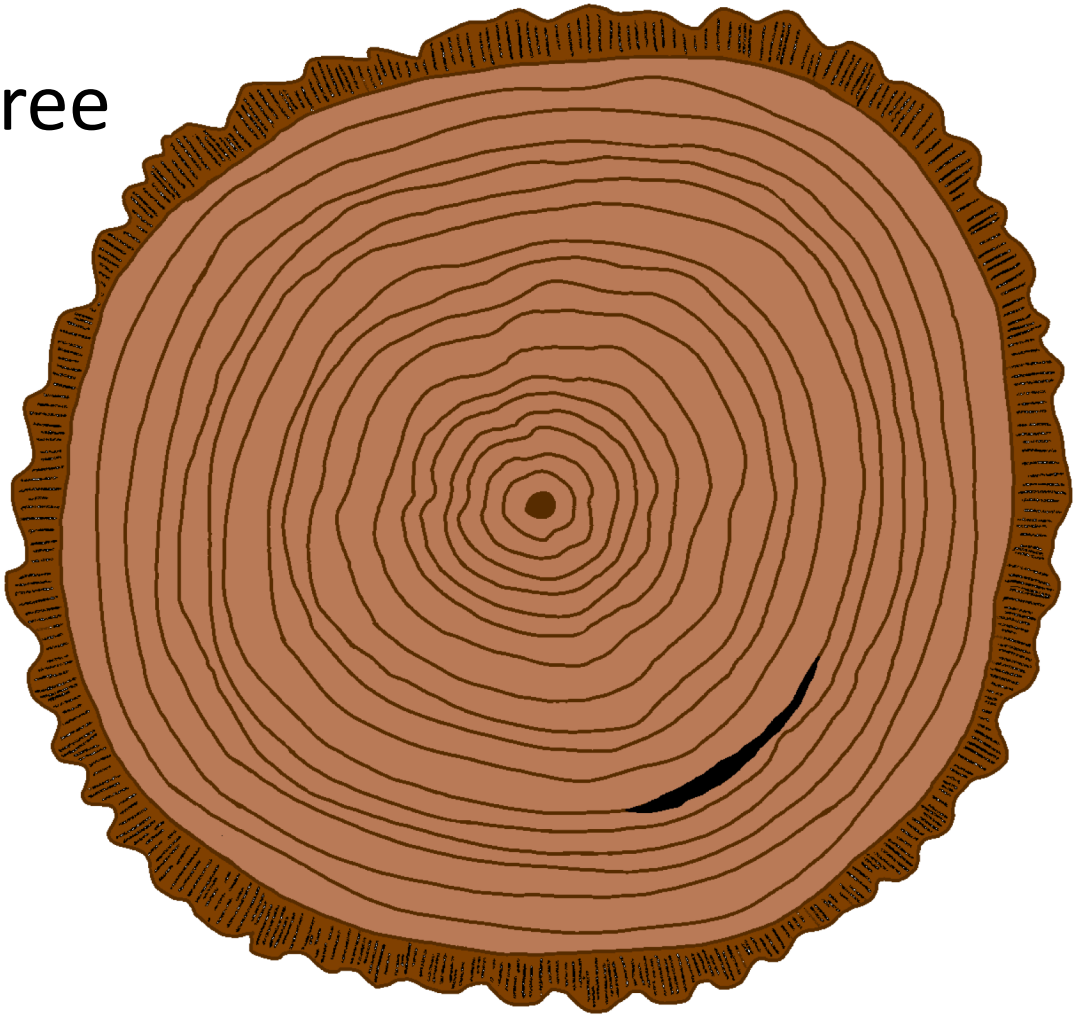

How old was this tree when there was a fire?
12 years old

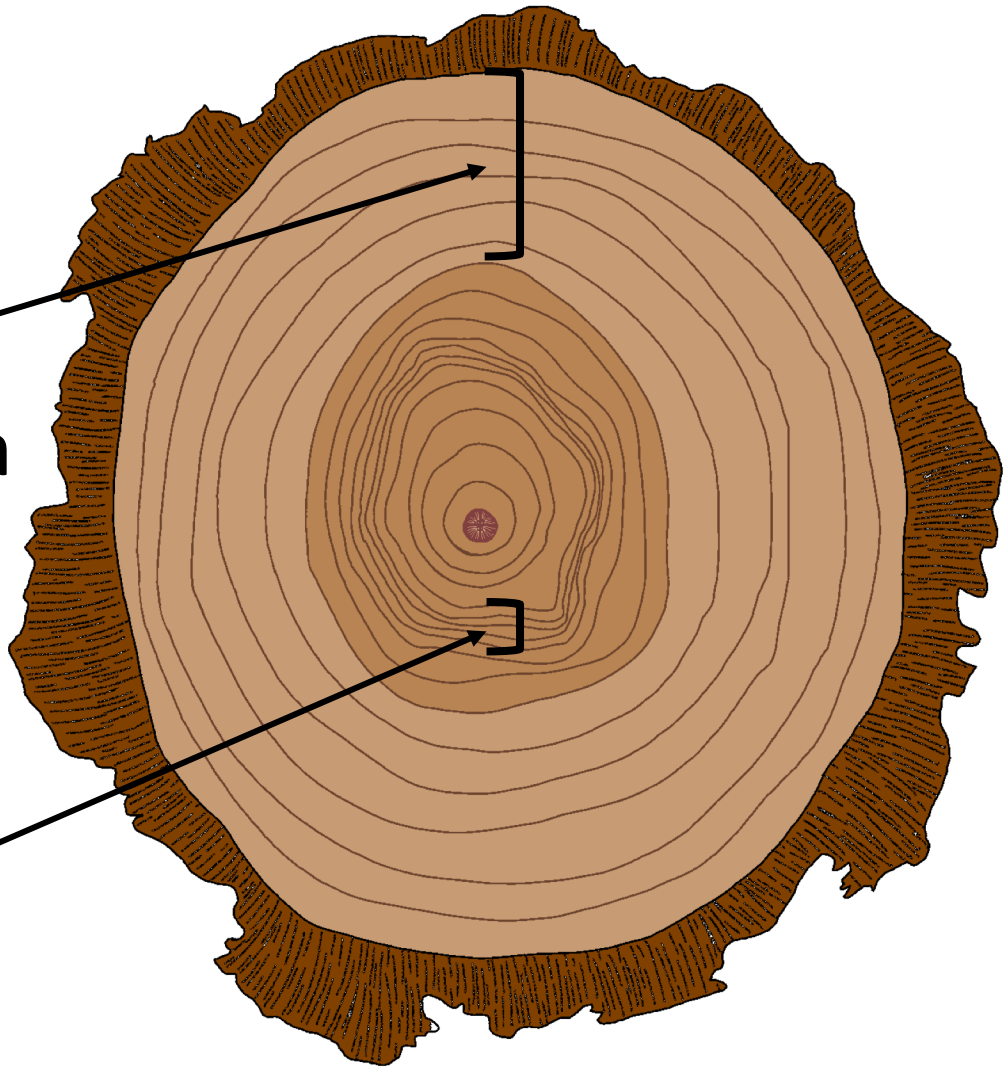

How old is this tree?
18 years old

Which years had the best growing conditions (like enough water and sunlight for the tree to grow)?

Which years were there poor growing conditions?

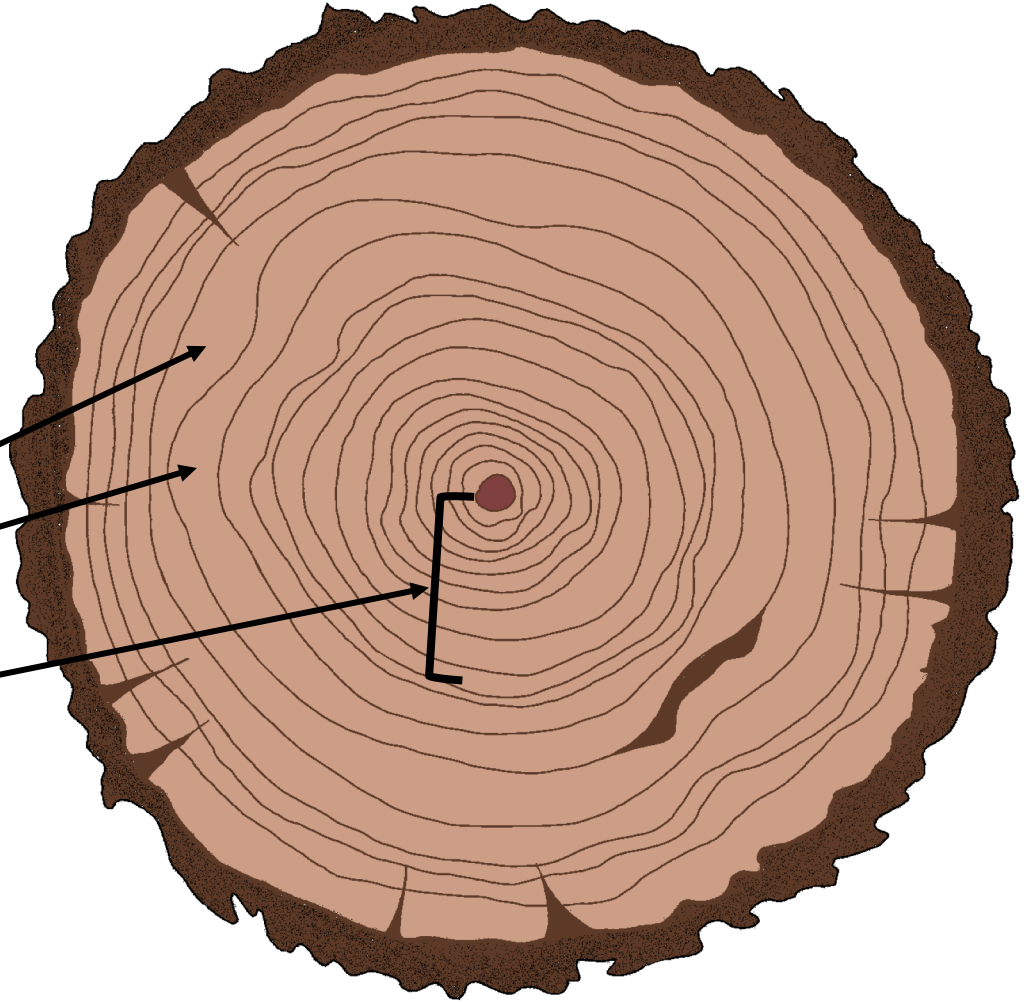

How old is this tree?
18 years old

How old was this tree when there was a fire?
13 years old

Which years had the best and worst growing conditions?

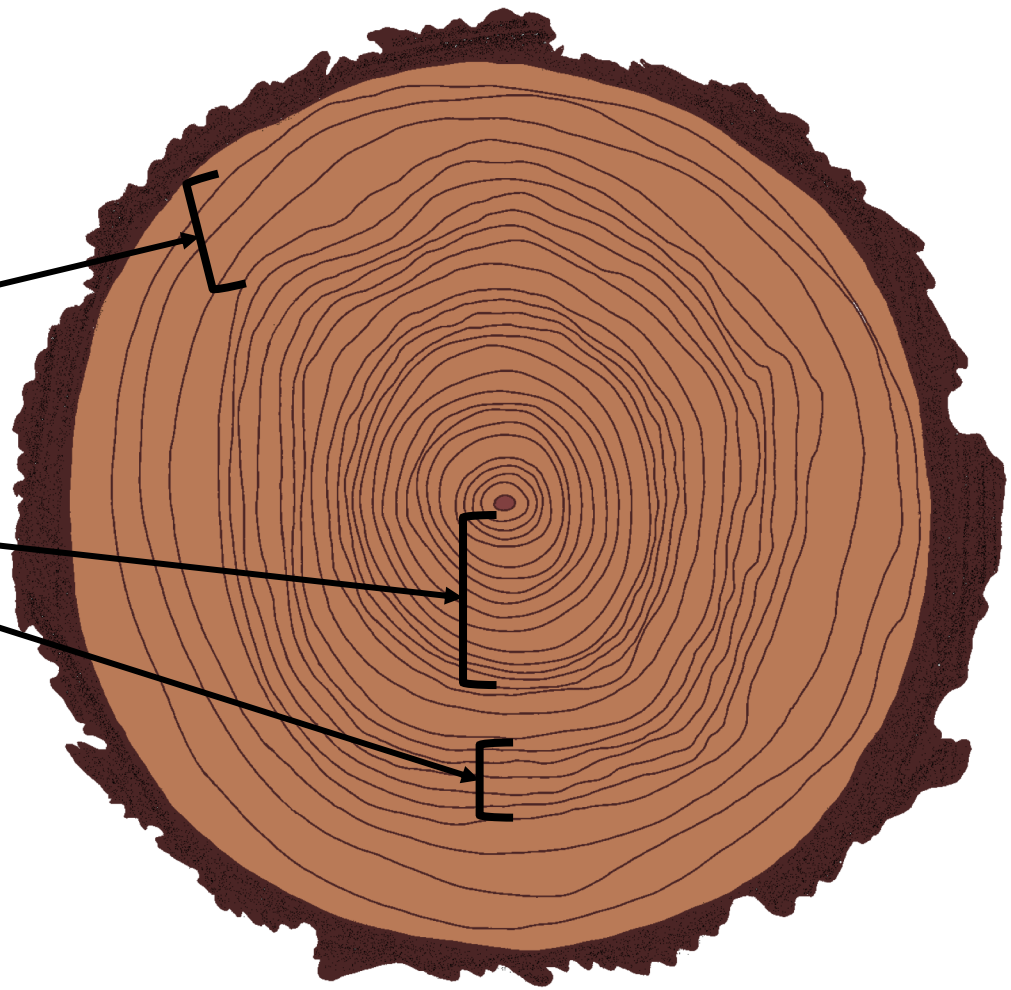

How old is this tree? 28 years old

Which years had the best and worst growing conditions?

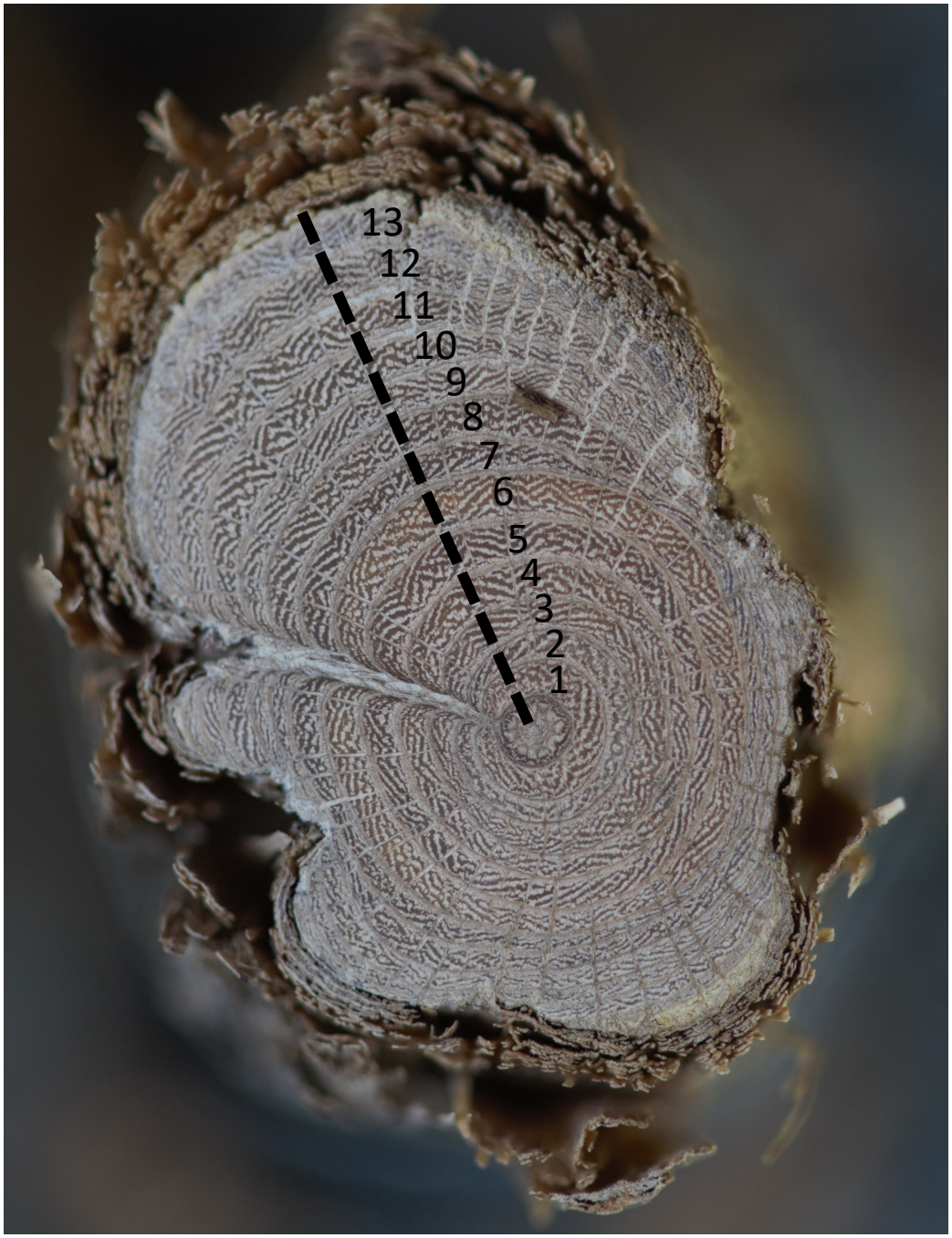

How old is this sagebrush plant?
13 years old

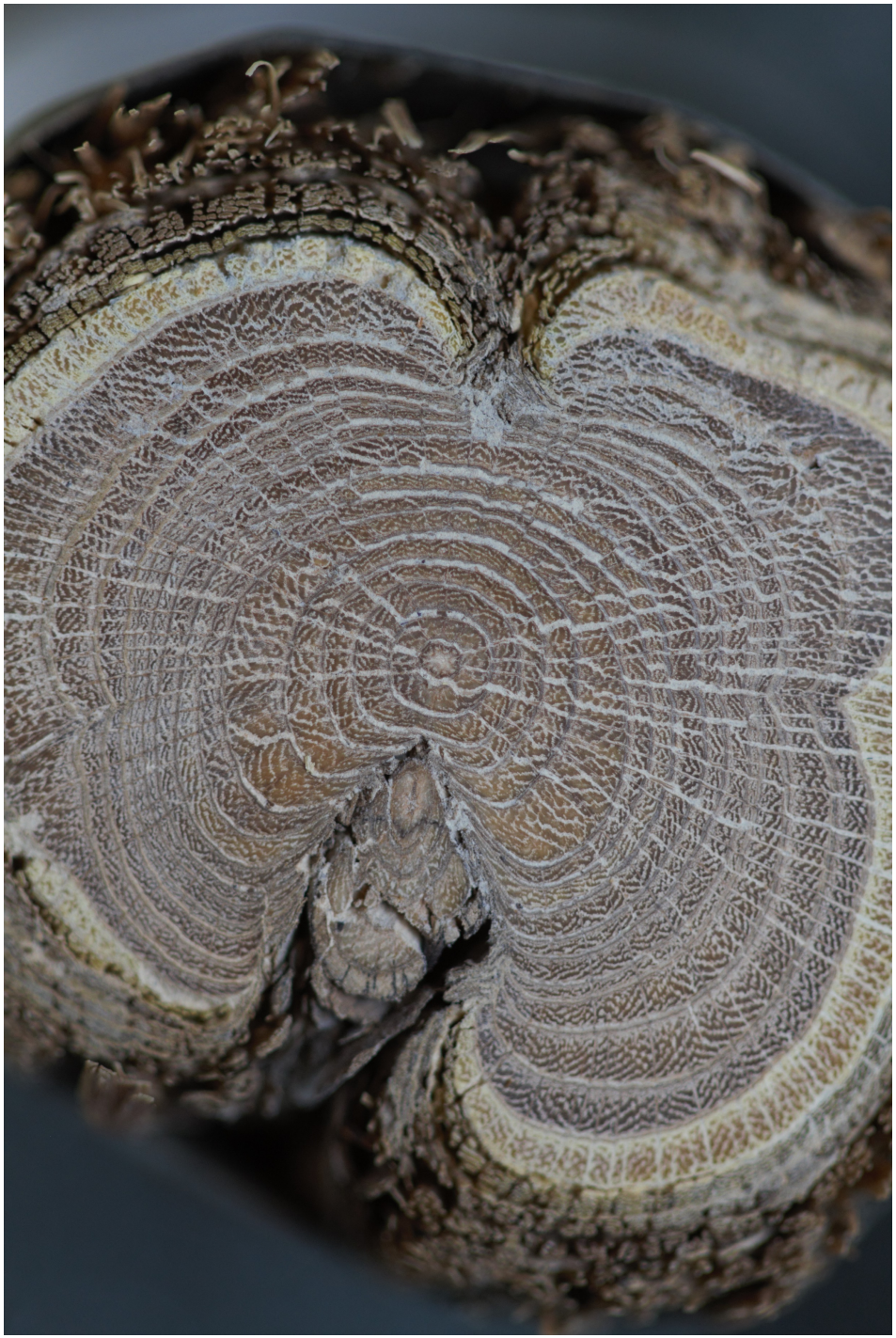

How old is this sagebrush plant?
15 years old